VIDYAA WORLD SCHOOL

WINTER HOLIDAY

HOME WORK

CLASS III

SESSION: 2023-2024

STUDENT NAME: _____

ROLL NO: _____

Winter Vacation is probably the best time of the year for you all; it's time for loads of fun, though we can't go out but getting pampered to no end and of course bonding with distant cousins can be done virtually.

School is fun too, with learning happening at all times, Winter vacation can also be a time for learning with lots of activities around.
Here are a few tasks for you to complete during the vacation. Do remember to complete the given tasks after reading them carefully.

Some Tips to make this holiday special:

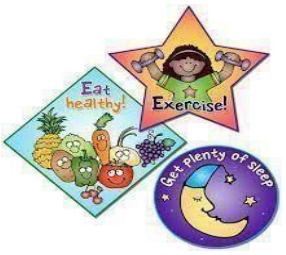

- Have a family dinner every day of the holidays.
- Play board games with your parent sand sibling sand show them who is the smartest.

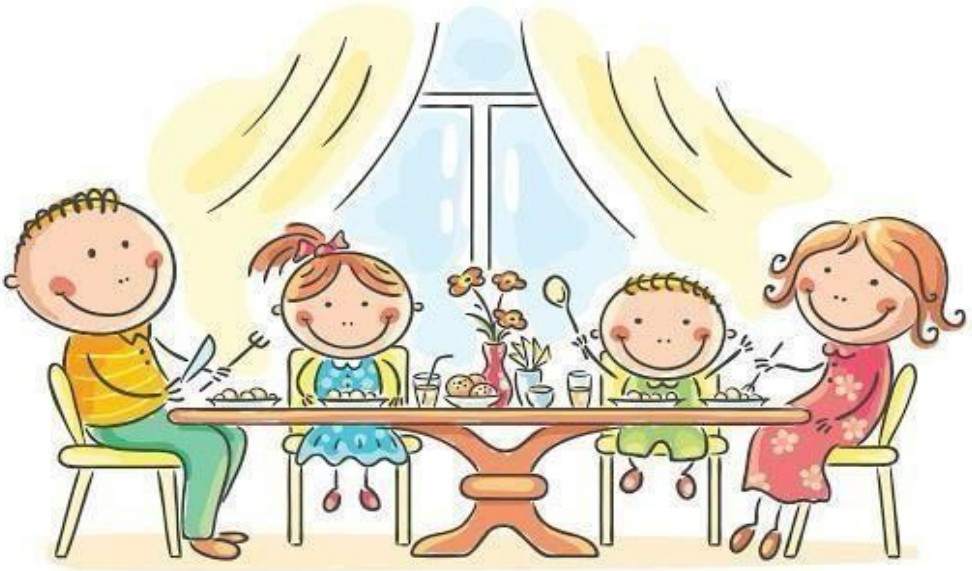

Spend some quality time with an elderly person in the family

Some useful tips for winter vacation

Do's

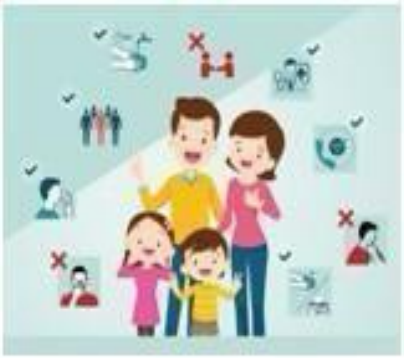

- Eat a nutritious diet with plenty of water. Include citrus fruits
- (orange, lemon, grapefruit) and vegetables which are rich in vitamin C, vitamin D containing foods (cheese, egg yolks) and zinc-containing foods (legumes, lentils, beans, and nuts).
- Wash your hands frequently, always with soap and water for at least 20 seconds or frequently use alcohol-based hand rub.
  Protect yourself and others.
- Be a leader in keeping yourself, your school, family and community healthy.
- Cough and sneeze into a tissue or your elbow and avoid touching your face, eyes, mouth and nose.
- Share what you learn about preventing disease with your
- Family and friends, especially with younger children.

Don'ts:

- Do not share cups, eating, utensils, food or drinks with others.
- Do not have close contacts with a sick person.
- Do not participate in large gatherings.
- Do not touch your face, nose and eyes without washing hands.
- Don't dirty your place of living.
- Don't have junk food.
- Don't watch too much TV.
- Don't waste time being lazy.

CLASS-III
SUBJECT: ENGLISH

Q1) Read the passage and answer the questions that follow.

Ten minutes later I undid my seat straps, pushed gently on the sides of my seat, bent my knees and floated slowly backwards out of my seat. I sat on the ceiling of my cabin and smiled down at Mary.

Mary also undid her straps and pushed the seat. But she pushed too hard and shot up to the ceiling. Helen and I had to catch her.

I really love floating in space. We know people on the earth were watching us and we tried to put on a really good show. We probably looked like three people swimming under water.

Then we strapped ourselves into our seats and had our first meal. That's a difficult thing, too. If you don't spear the food properly with a fork, it floats away all over the place. Most of Mary's food floated away. We had to chase it round the cabin. The TV audience loved that.

1. Why were the women floating and not walking?

_____

2. Where did the writer sit?

_____

3. Why did the three astronauts put up a really good show?

_____

4. What did they pierce their food with?

_____

5. What did the TV audience love? Why do you think they enjoyed it?

_____

_____

_____

Q2)

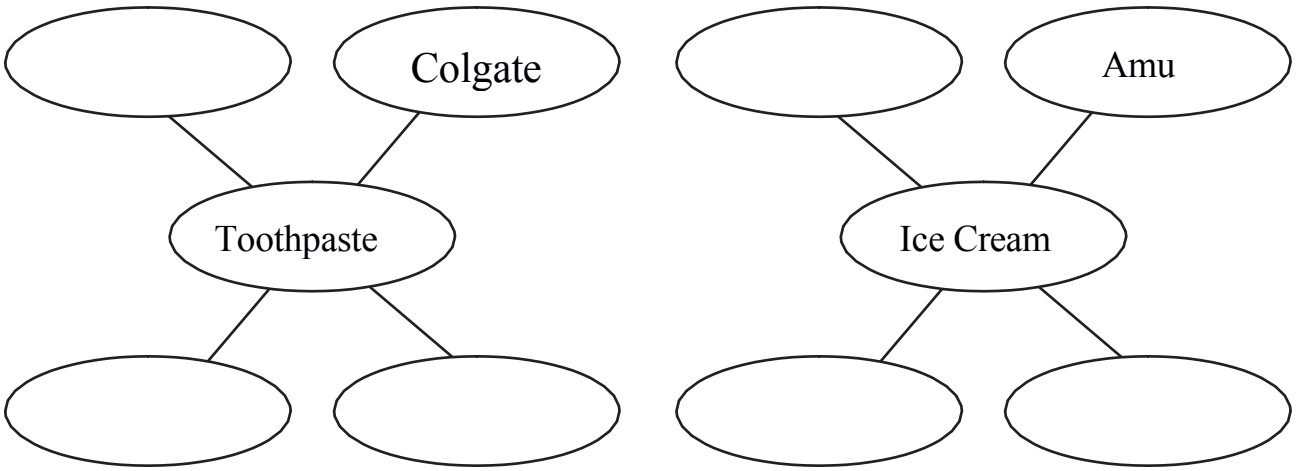

Write proper nouns (special names)for the following common nouns.

Q3) Rewrite the following sentences changing the gender of the under lined nouns.

1. The bride groom was a young man.

   _____

2. My sister knows your husband.

   _____

3. My uncle is a good host.

   _____

4. This girl is my niece.

   _____

5. The head master advised the boys to work hard.

   _____

Q4) Circle the odd one out.

1.	sty	den	nurse	nest	hive
2.	steel	wood	iron	brass	book
3.	teacher	library	doctor	patient	lawyer
4.	Yamuna	coffee	Thames	Nile	Narmada

हिंदी

नाम..... कक्षा – 3

,,,

प्रश्न चित्र पहचानकर उनके दो–दो पर्यायवाची लिखिए –

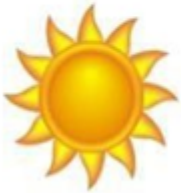

.....

.....

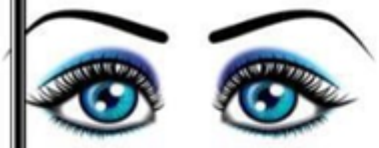

.....

.....

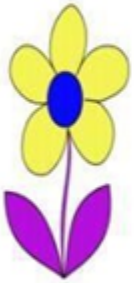

.....

.....

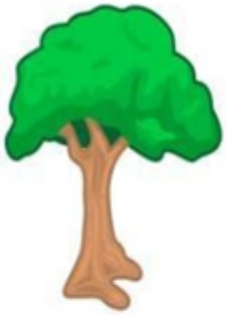

.....

.....

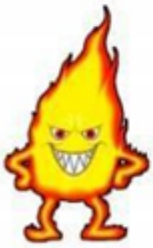

.....

.....

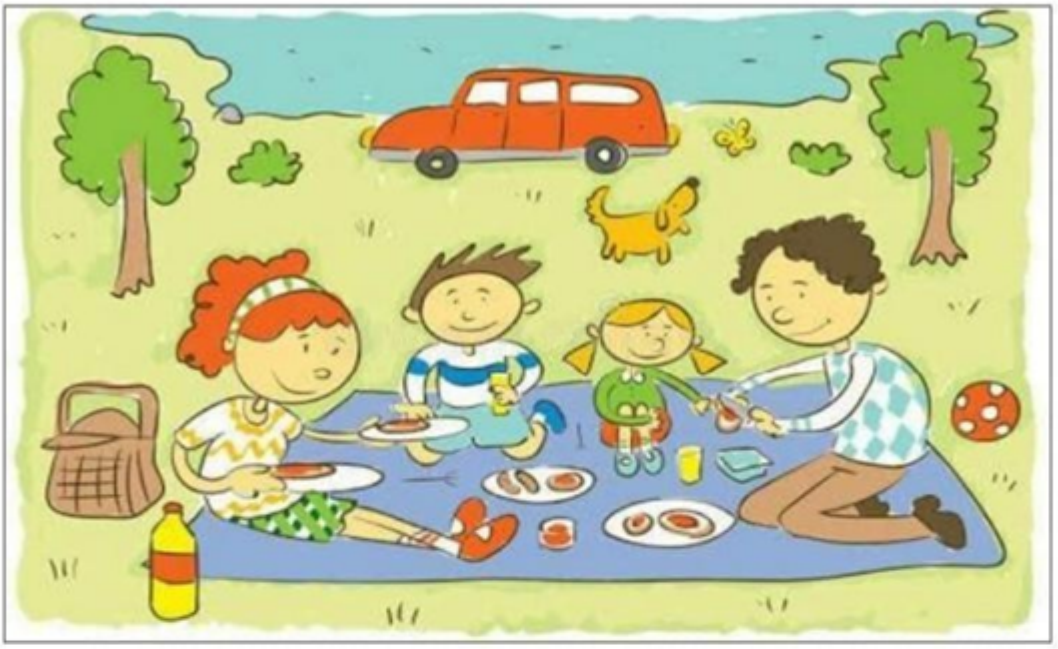

प्रश्न – चित्र वर्णन करिए–

संज्ञा

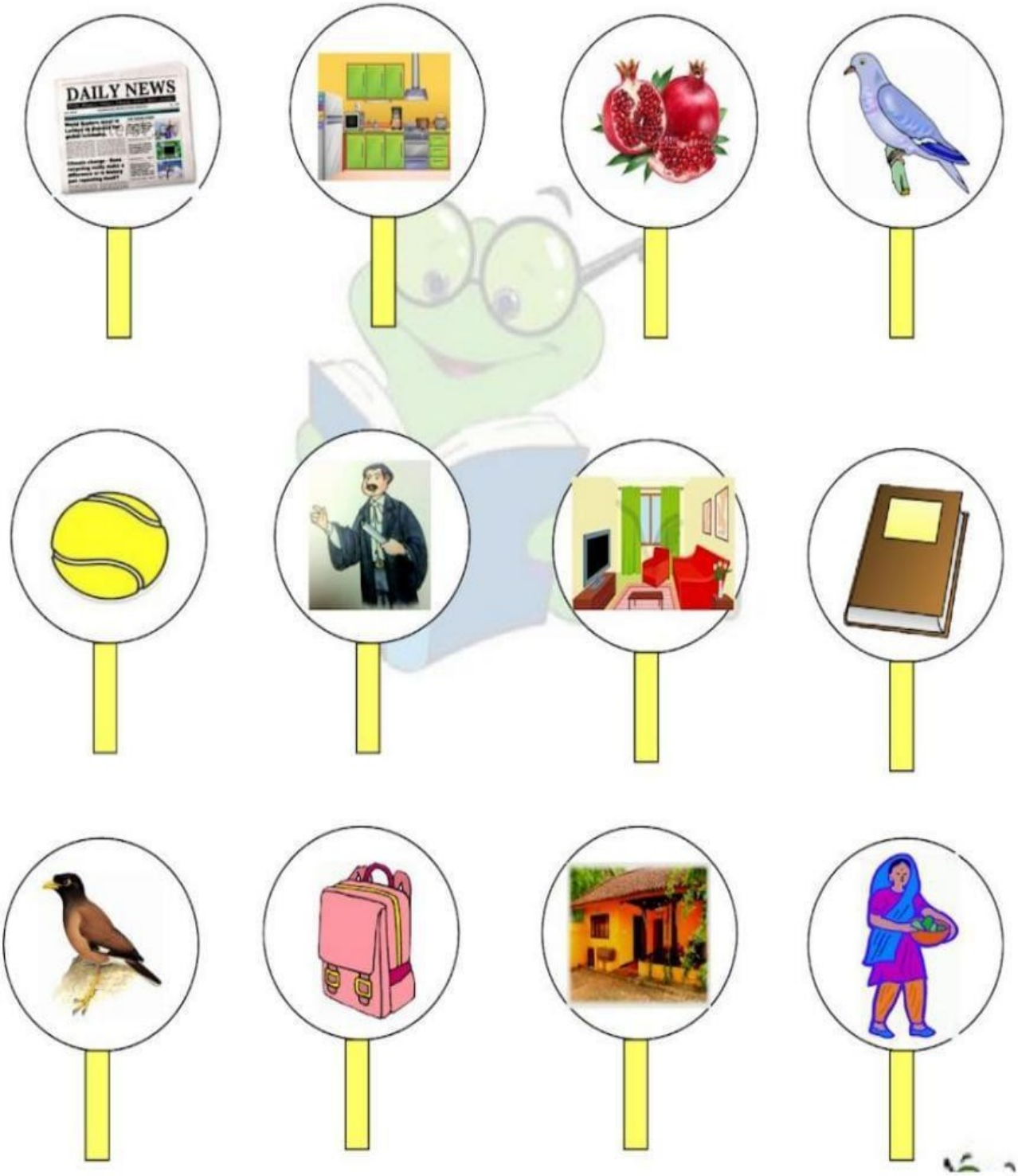

वर्ग के अनुसार चित्रों को छाँट कर अलग करो –

● व्यक्ति, ● जानवर, ● स्थान, ● वस्तु

SUBJECT: MATHEMATICS

1. Circle the largest number-

a)526	517	562	518
b)679	697	687	678
c)3298	3169	3578	3346
d)8123	8569	8268	8939

2. Write the place value and face value of each digit in the following numbers -

a) 5467
b) 2583
c) 3729
d) 5094

3. Put the correct sign>, <or=.

a. 3,678 ☐ 5,869

b. 1,359 ☐ 1,245

c. 6,891 ☐ 9,895

d. 2,013 ☐ 3,102

4. Write each of the following in the expanded form.

a) 765I= _____
b) 8093 = _____
c)8666 = _____

5. What comes before and after to the given numbers?

S.NO	BEFORE	NUMBERS	AFTER
a		789	
b		5299	
c		599	

6. Write the name of each of the following numbers–

a) 525

b) 320

c) 927

7. Complete the series:

a)

2001	2002			2005
2006		2008		
2011			2014	

b)

8601		**8603**		**8605**
	8607		8609	
8611			8614	
	8617			8620

8. Write the short form of the following----

a) 900 + 30 + 2 = _____

b) 700+ 2 =_____

c) 100 + 20 + 3 = _____

9. Circle the smallest number.

a) 412,455,318,680

b) 213,549,414,893

c) 766,805,795,545

10. Write the number all for each of the following----

a) Seven thousand eight hundred and ninety-two_____

b) Five thousand six hundred and twenty-one _____

c) Nine thousand nine hundred and ninety-nine_____

d) Six thousand and six hundred _____

1. **Circle the odd numbers and underline the even numbers.**

a)4,261	4,172	4,677	4,184
b)279	397	487	578
c)6,298	6,169	7,578	8,346
d)9,123	9,569	9,268	9,939

2. Write the predecessor so f the following----

a) 2,140
b) 4,362
c) 4,159
d) 7,789

3. Put the correct sign>,<or=

a)3,678 ☐ 5,869

b)1,359 ☐ 1,245

c)6,891 ☐ 9,895

d)2,013 ☐ 3,102

4. Arrange each of the following is ascending order.

a) 1,112,336,9,001,8,213 _____

b) 5,539,5,583,5,577, 5,561 _____

c) 6,666,6,869,6,787,6,582 _____

SUBJECT:

EVS

1. Write any four ill effects of eating junk food.

1._____

_____

2. _____

3. _____

4. _____

State whether the following statements are true or false-

a. Garbage attracts disease causing germs._____

b. A clean house is not very important for our health._____

c. Pesticides are harmful chemicals._____

d. Big cities have multi - storeyed buildings and houses._____

e. Microwave cooking is an oldest method of cooking._____

Choose the correct option-

a_____ are mostly found in villages.

.Kutcha

.Pucca

b. We musts pray our house with____ _.

.Pesticides

.Water spray

c. We must keep our house neat and____ _.

.dirty

.clean

d. To stay healthy, We must drink plenty of_____ _.

.water

.cola

1. Which kind of garbage can be disposed off in the following containers-

a. Biodegradablewaste(Green)_____

b. Non-biodegradable waste(blue)

_____

c. Hazardous waste(Red)

_____

2. Make a list of healthy five items that you consume without any skip.

3.

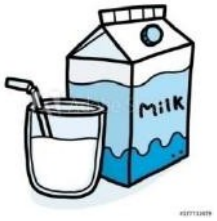

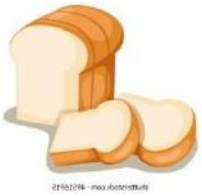

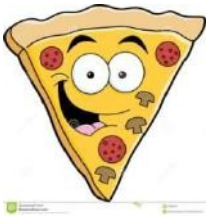

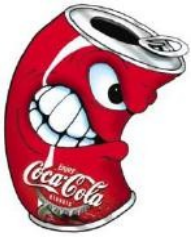

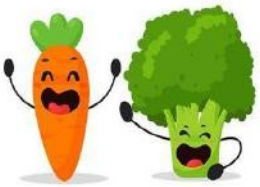

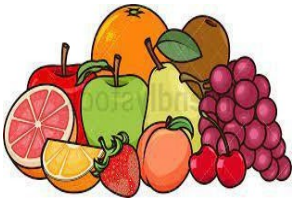

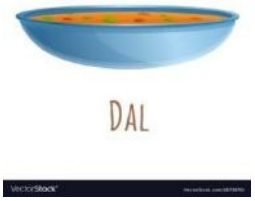

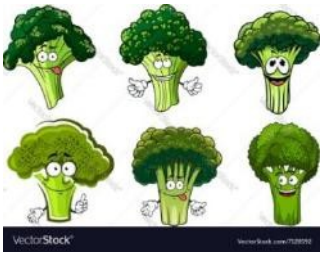

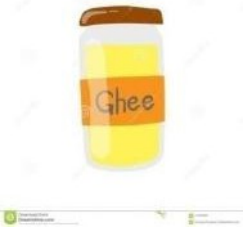

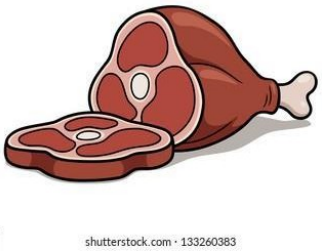

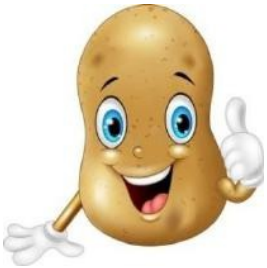

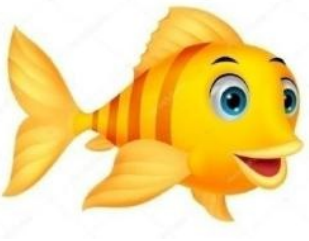

Classify among the pictures-Energy giving food, Body-building food, Protective food items-

A part from the holiday home work students are advised to:

- **Practice**
  English-cursive hand writing - two pages every day.